Name _____

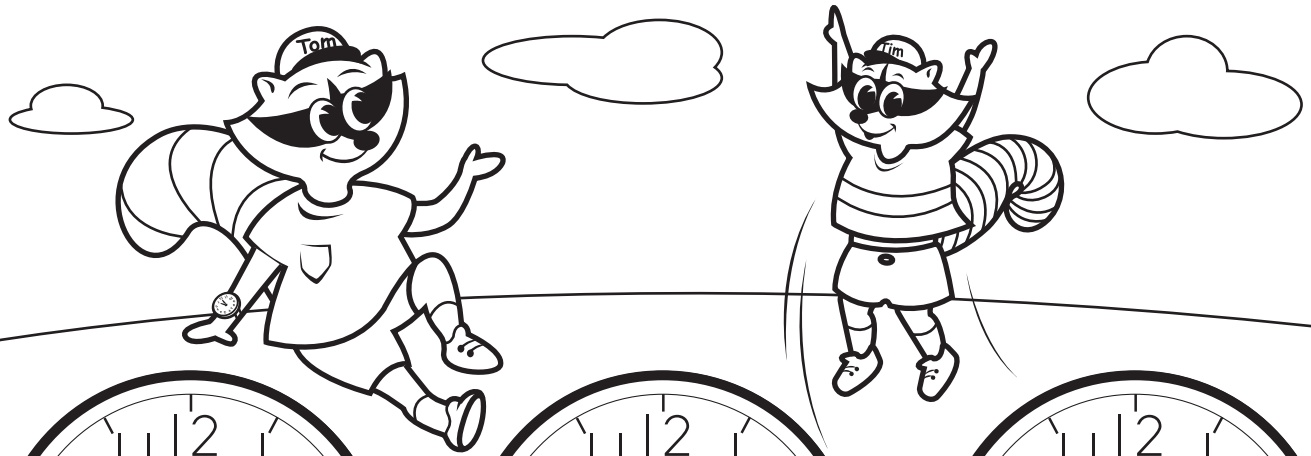

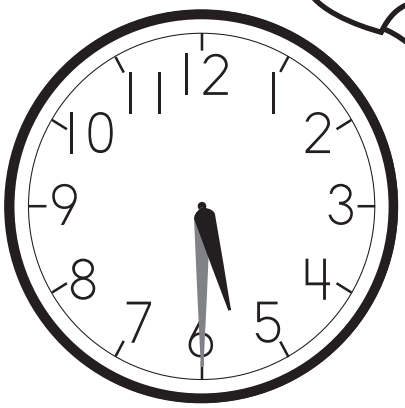

Take-AwayTom told Tim that when the **hour hand** is between two numbers, the smaller number is chosen and named first. Since Tim is smaller than Tom he feels it's "about time" the smaller guy goes first! Write the correct time in the clock faces below.

5:30

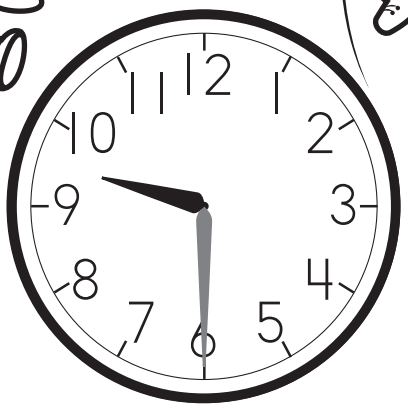

:30

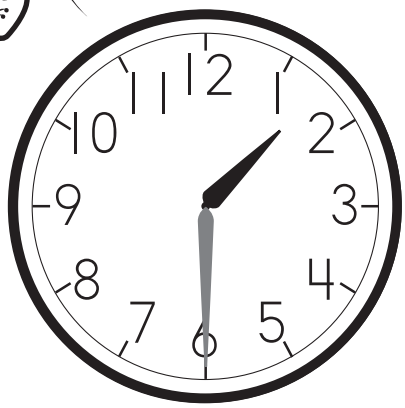

:30

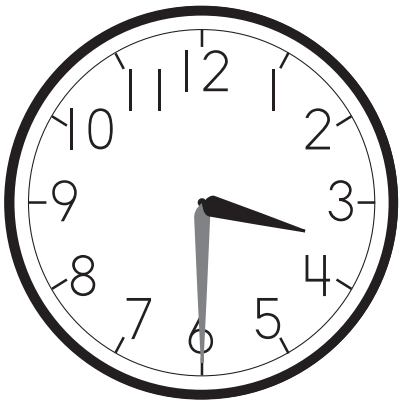

:30

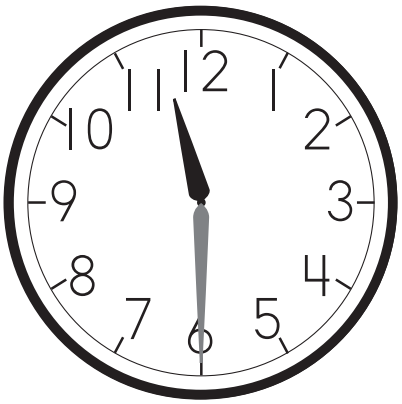

:30

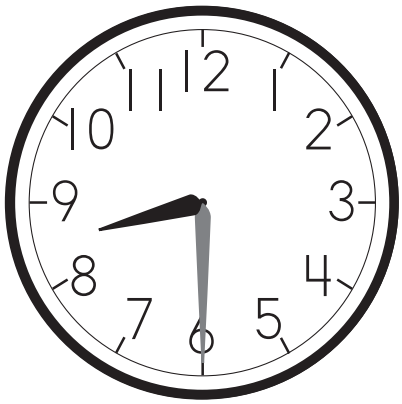

:30

©2025 TOUCHMATH

Name _____

Ring the tool you would use to measure the puppy's **height**.

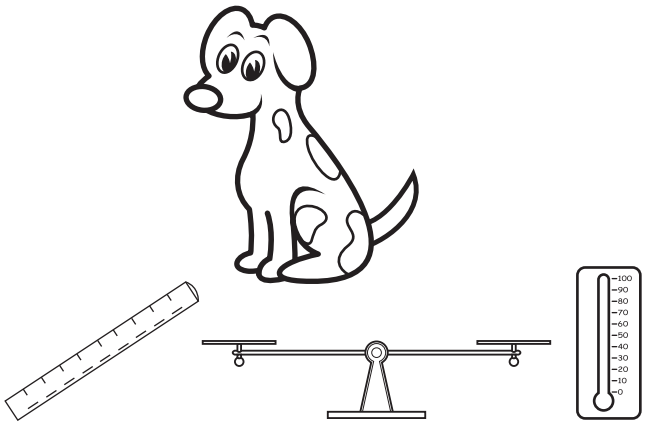

Ring the tool you would use to measure the **temperature** of the water.

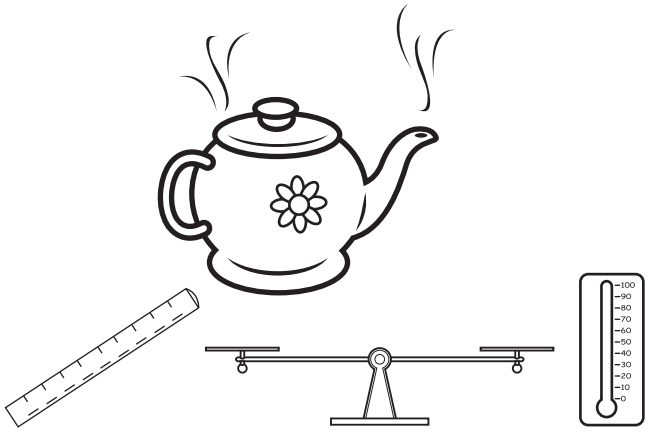

Ring the tool you would use to measure the **weight** of a banana compared to an apple.

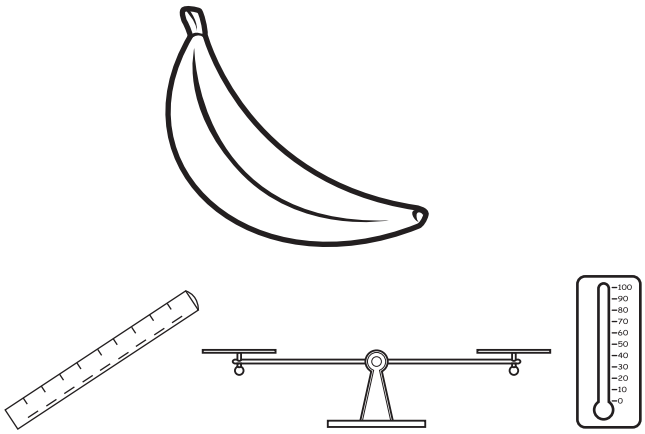

Ring the tool you would use to measure the boot's **height**.

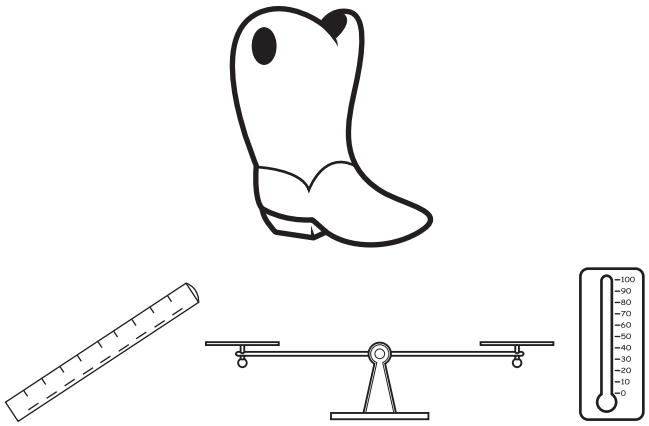

Ring the tool you would use to measure the **temperature** outside.

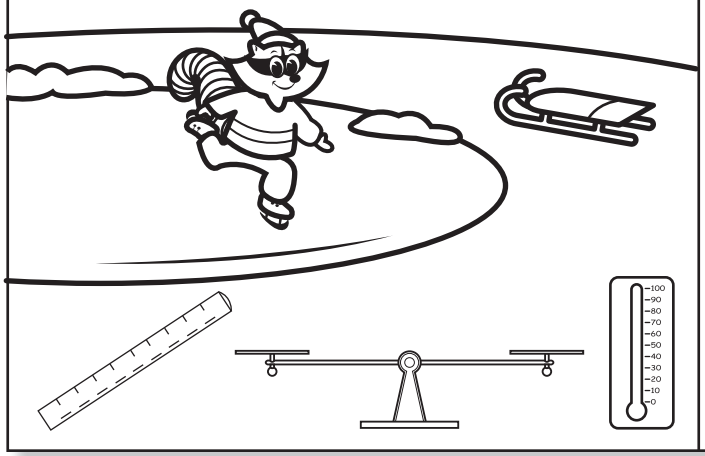

Ring the tool you would use to measure the **weight** of 1 block compared to 2 blocks.

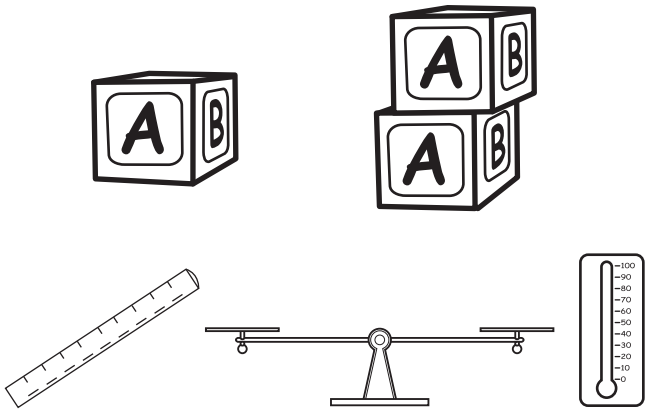

©2025 TOUCHMATH