Name _____

Touch and count to **add** the sleds. Write the **total**. Now practice reading the **addition sentence**.

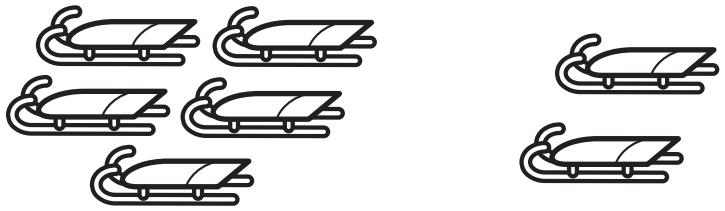

Touch and count to **add** the snow saucers. Write the **sum**.

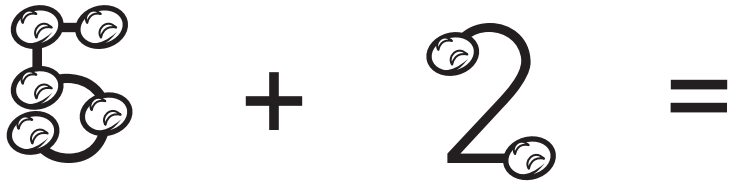

Touch and count to **add**. Trace, then solve.

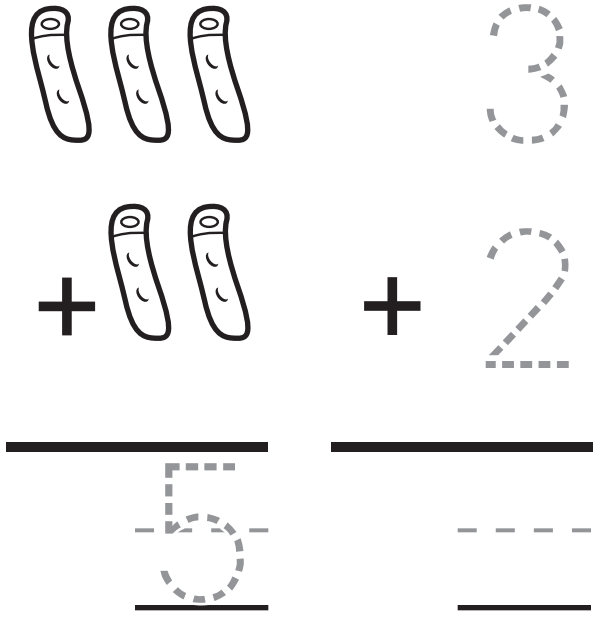

Touch and count to **add**. Trace, then solve.

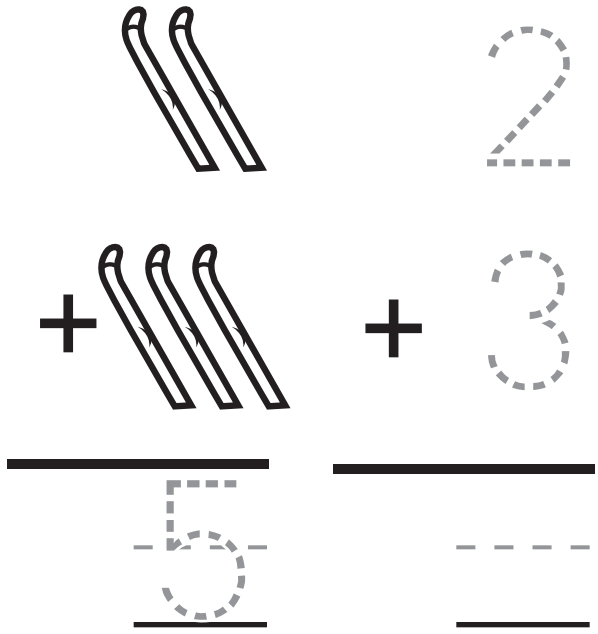

Name _____

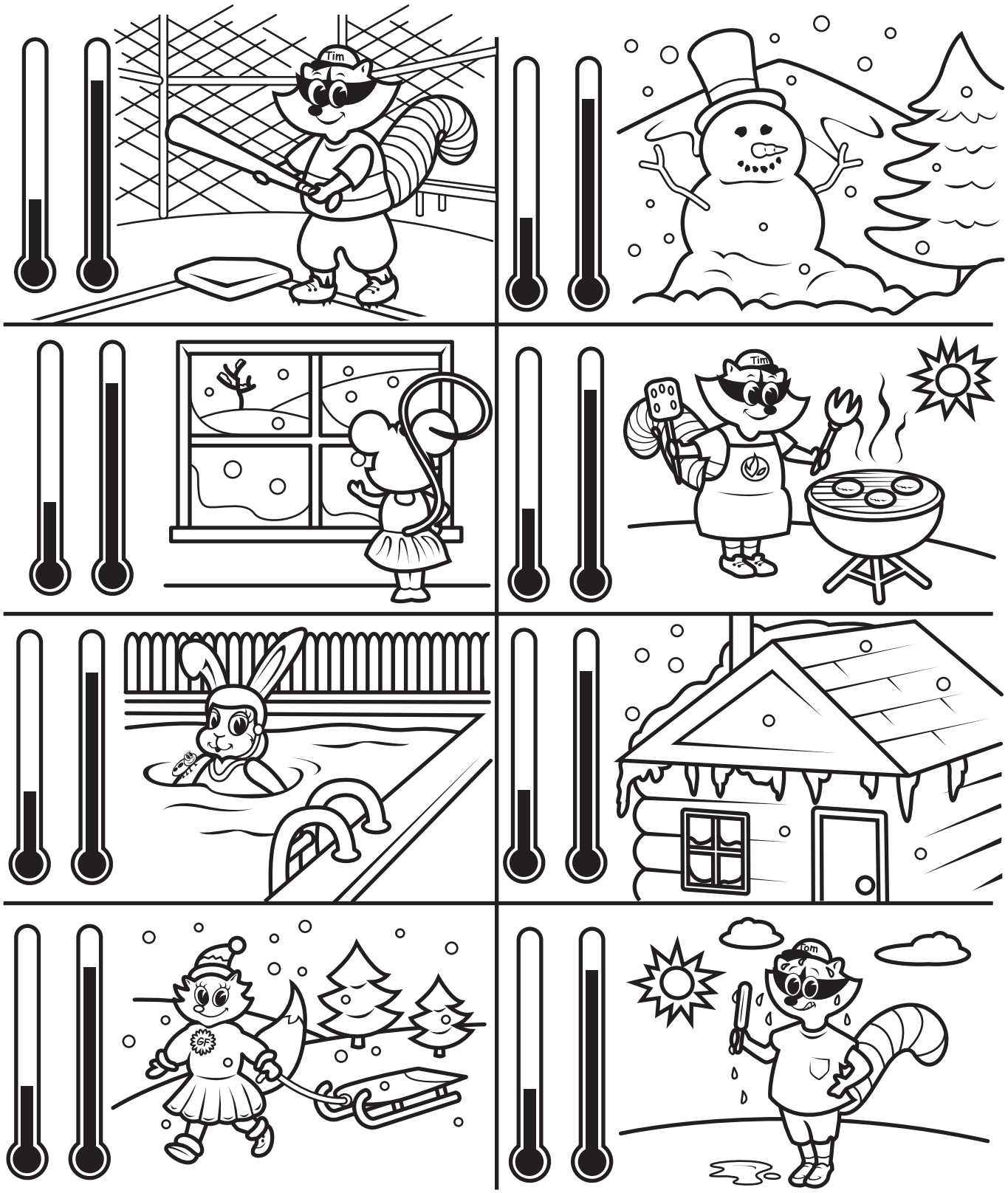

Ring the **thermometer** with the outdoor **temperature** shown in each picture.