Work from left to right to solve the problems. Follow the answers through the maze.

1 $5\overline{)20}$	2 $3\overline{)15}$
3 $2\overline{)12}$	4 $4\overline{)28}$
5 $1\overline{)9}$	6 $5\overline{)5}$
7 $4\overline{)8}$	8 $2\overline{)0}$
9 $3\overline{)24}$	10 $4\overline{)12}$

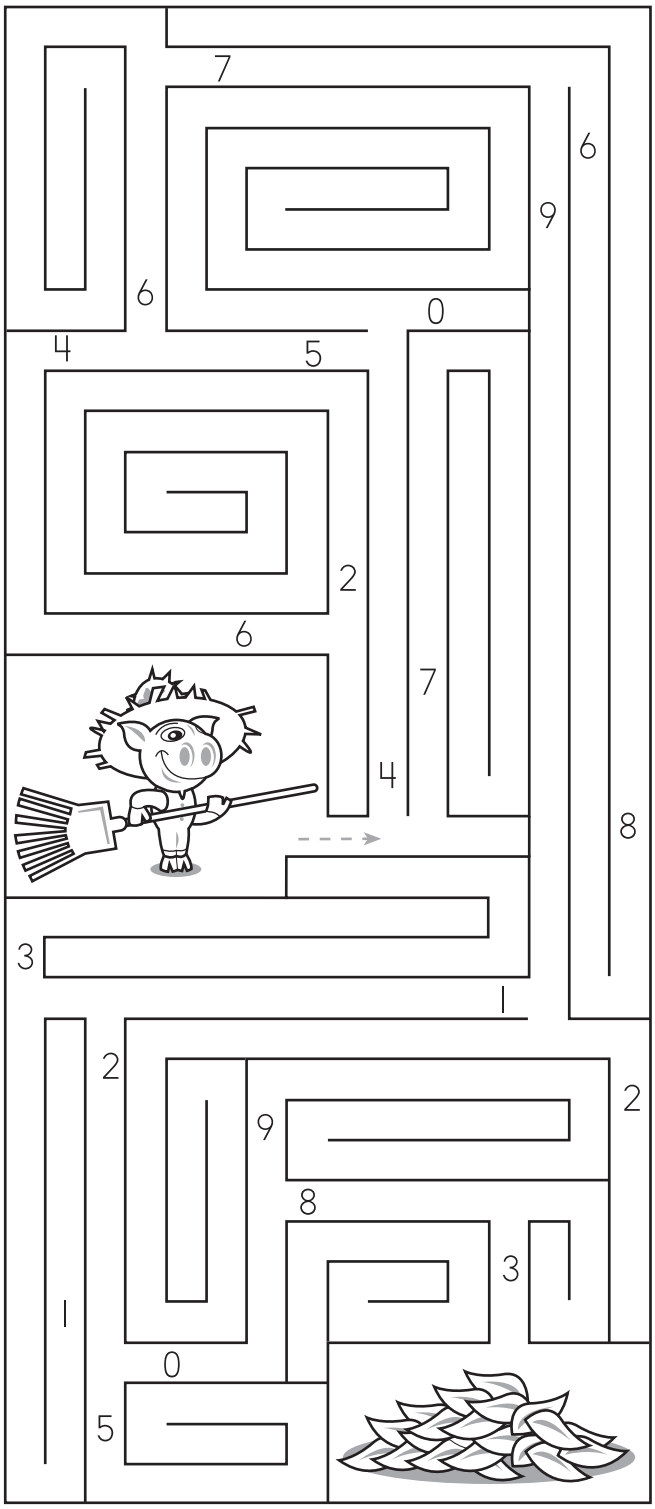

Read the number next to each owl. Then ring three addition sentences with that sum.

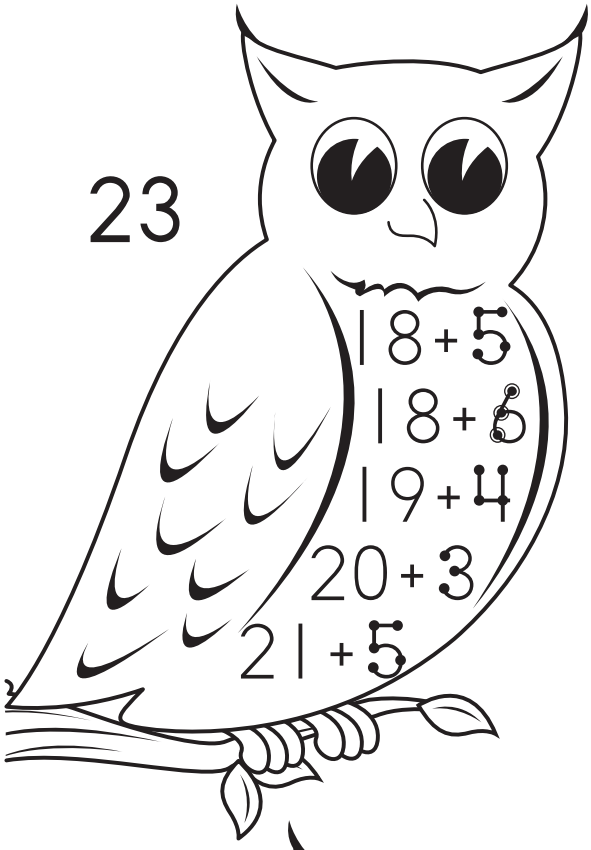

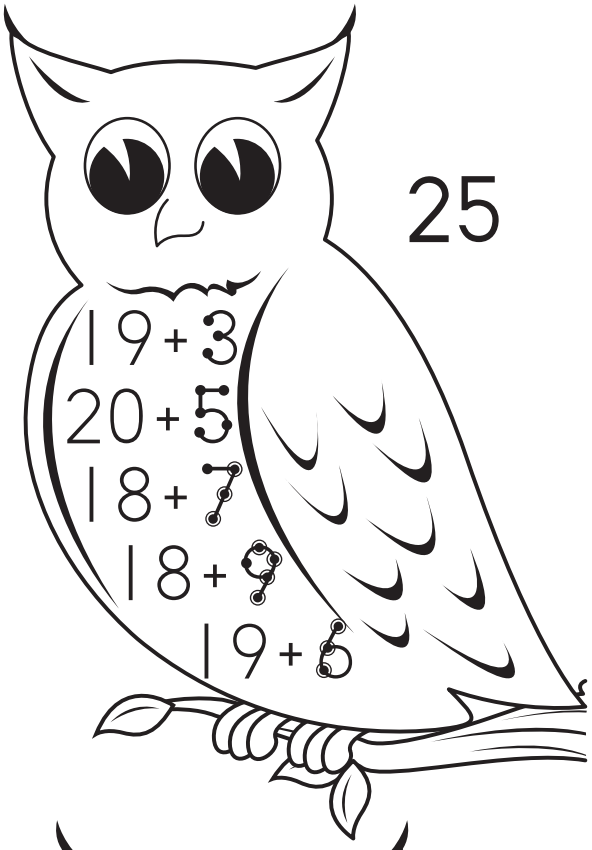

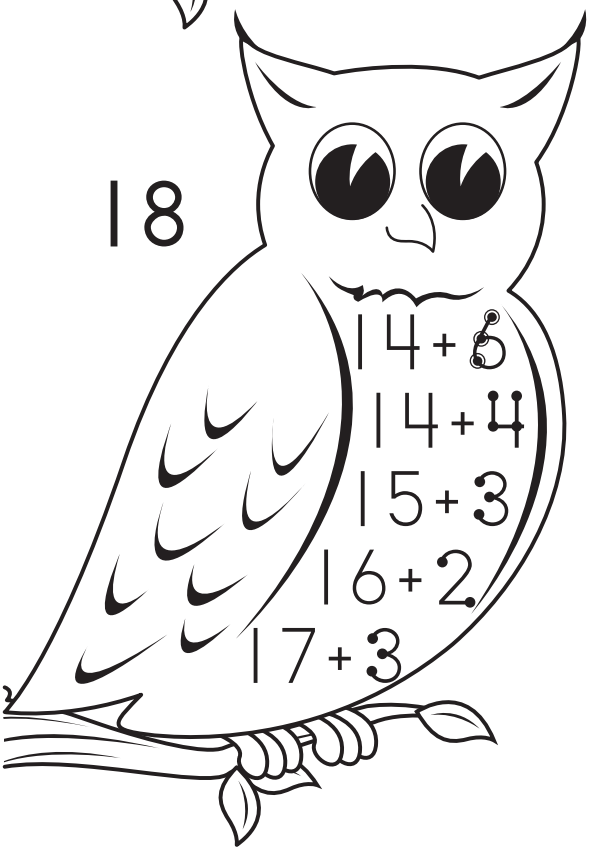

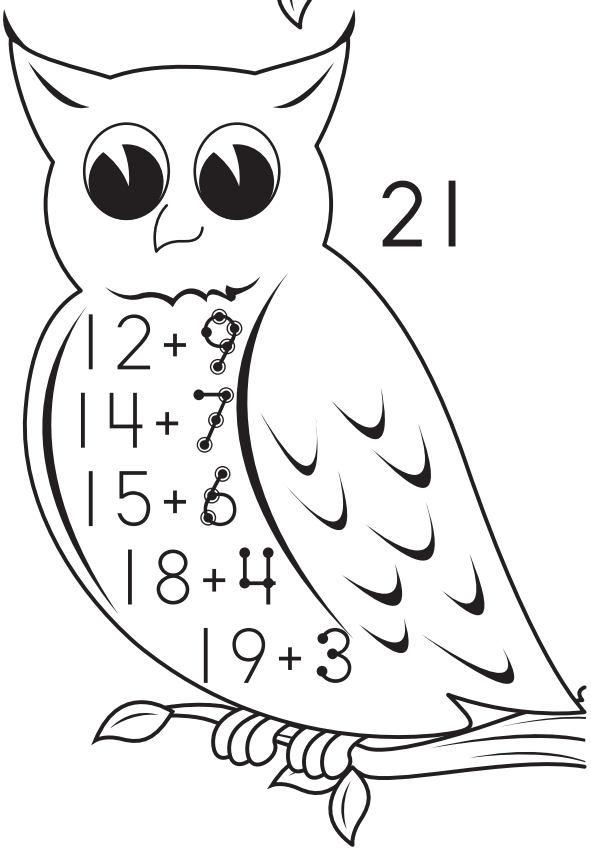