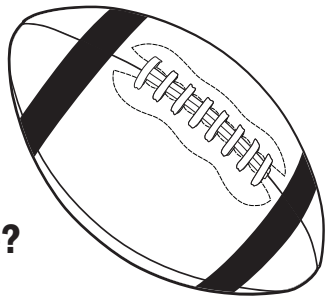

Make an X in each square as you skip count by 4s to 40 four times.
Copy the letters from the marked boxes in order to the lines below.

What did Frank Flea say to tFern Flea as they left the football game?

B 3	G 5	D ~~4~~	I 6	O ~~8~~	C 10	J 11	B 9	R 13	Y 12	S 11	C 2	V 15	O 16
U 20	S 21	B 22	W 24	X 25	R 26	G 27	A 28	Z 26	B 27	I 30	C 29	X 17	J 16
Q 18	Z 20	I 29	S 30	C 31	N 32	J 33	Y 34	I 35	G 34	T 36	S 37	B 38	T 40
I 2	O 4	C 5	B 6	J 7	S 5	H 8	K 9	J 10	C 7	B 11	Q 10	E 11	O 12
V 14	B 15	P 16	K 17	G 18	O 20	R 21	V 22	B 23	N 24	Z 25	C 26	I 27	K 25
H 28	X 29	I 30	B 31	O 32	Q 33	G 31	B 32	K 34	S 35	M 36	G 38	X 35	B 37
K 39	E 40	Q 1	R 2	J 3	S 2	O 4	C 5	B 6	R 8	I 10	V 11	B 13	G 12
G 14	K 15	B 18	E 16	C 17	B 18	J 19	T 20	Q 21	I 22	X 23	O 24	V 25	Z 26
N 28	C 26	K 29	X 30	T 32	S 31	G 33	V 34	Z 35	H 36	B 37	C 38	J 39	G 35
R 36	K 37	E 40	Z 41	C 43	B 44	I 3	K 2	N 4	X 6	J 7	R 9	C 10	S 11
B 13	I 14	S 11	Z 7	G 9	D 5	E 8	B 7	C 6	S 11	W 12	S 13	B 15	X 14
G 15	Y 17	F 16	Q 17	C 18	J 19	I 21	L 20	B 22	X 23	Q 25	C 20	E 24	S 23
J 21	S 23	C 25	V 27	A 28	X 30	G 31	B 33	D 29	Z 30	W 32	B 33	J 34	K 35
R 37	C 39	B 38	I 34	Z 35	A 36	X 37	C 38	V 39	Y 40	K 41	G 43	Q 45	S 47

D O ___ ____ __ ___ __ ____

__ ___ __ ___ ___ _____ ?

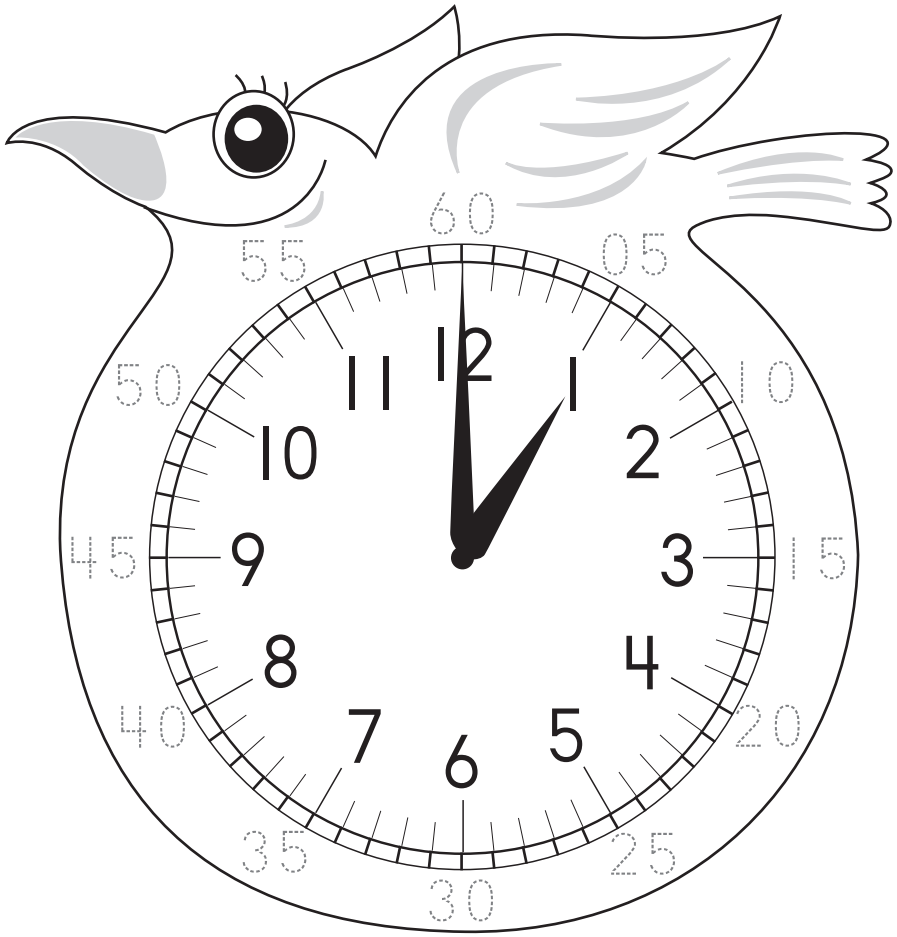

The long minute hand moves around a clock face to measure the 60 minute hour. Each time the minute hand moves to the next numeral on the clock face, 5 minutes have passed. Trace the numbers as you count by 5.

The long minute hand shows that a quarter past the hour is 15 minutes past the hour. Finish the sentences next to the clocks.

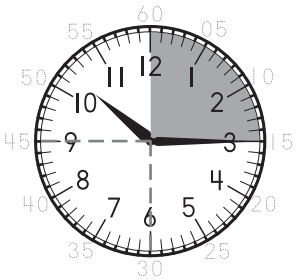

The clock reads

_____

or

a quarter past _____.

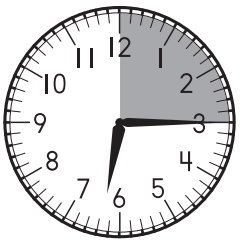

The clock reads

_____

or

a quarter past _____.

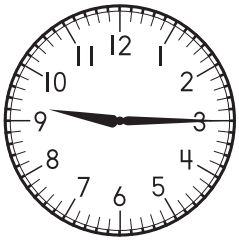

The clock reads

_____

or

a quarter past _____.

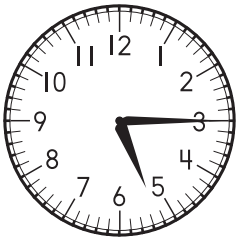

The clock reads

_____

or

a quarter past _____.