Write the **missing numbers** on the footballs.

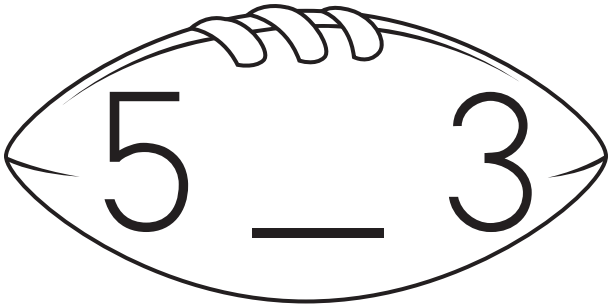

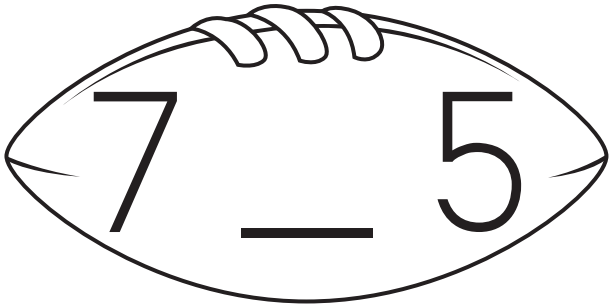

Draw a **set** of horseshoes with **fewer** shoes than the **set** shown.

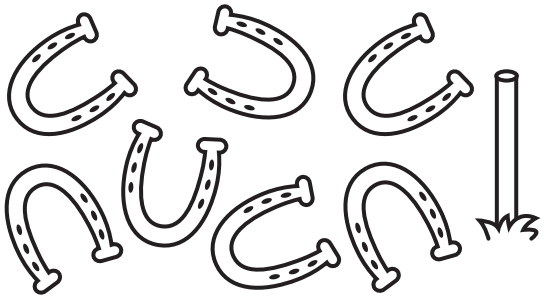

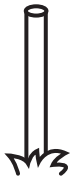

Write the numbers in order from 7 to 3 in the basketballs.

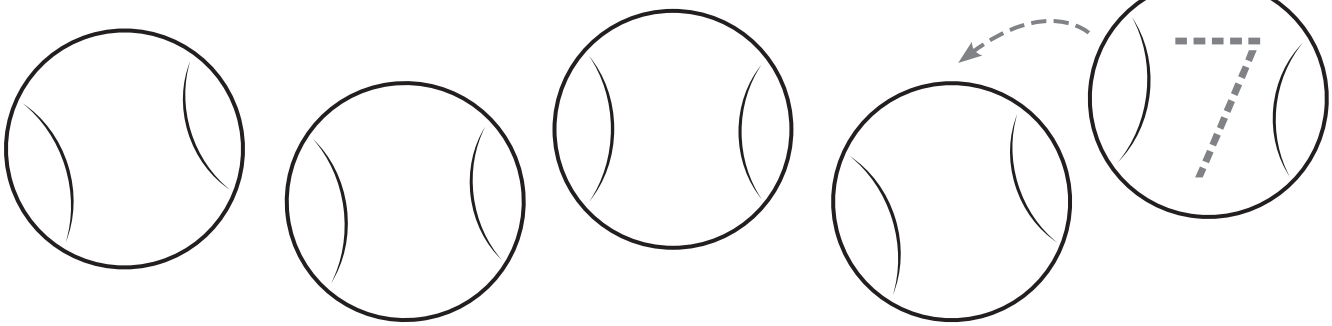

Draw **some** marbles in each bag. Then ring the bag with the **fewest** marbles.

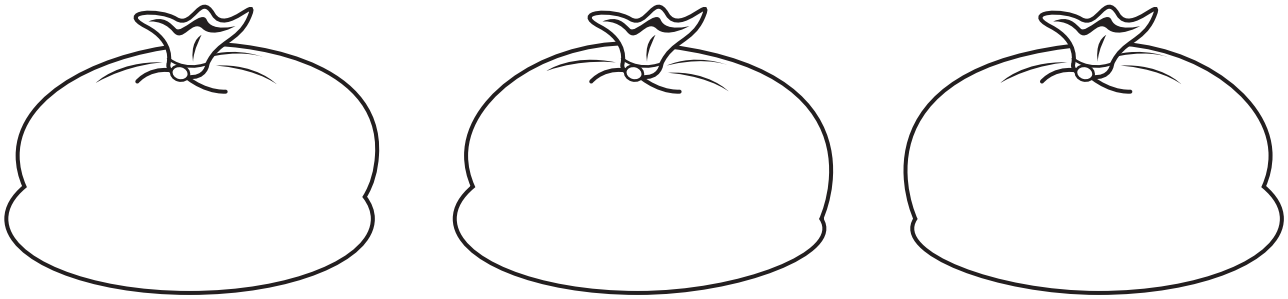

Draw footballs to show 1 **more** football **than** there are goal posts.

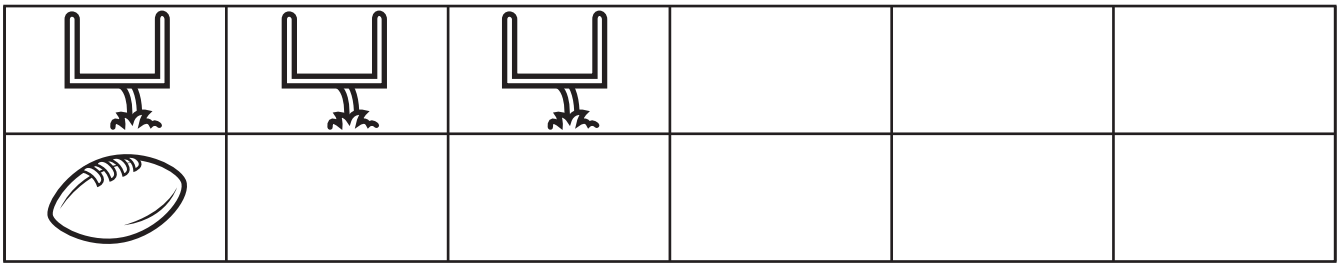

Touch and count the TouchPoints to **add**. Write the **sum**.

6 + 1 = ___

2 + 1 = ___

1 + 7 = ___

1 + 0 = ___

5 + 1 = ___

3 + 1 = ___