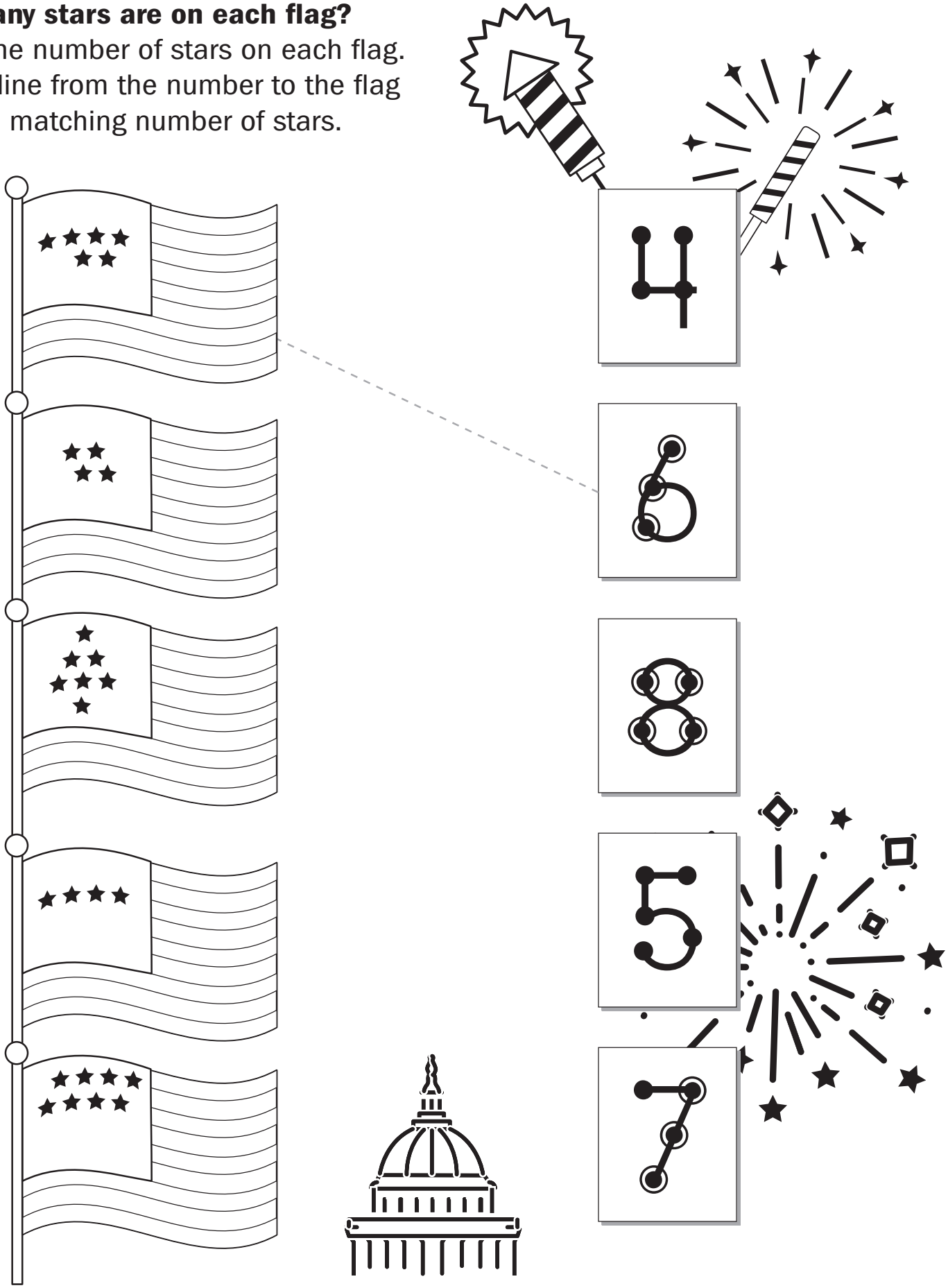

How many stars are on each flag?

Count the number of stars on each flag. Draw a line from the number to the flag with the matching number of stars.

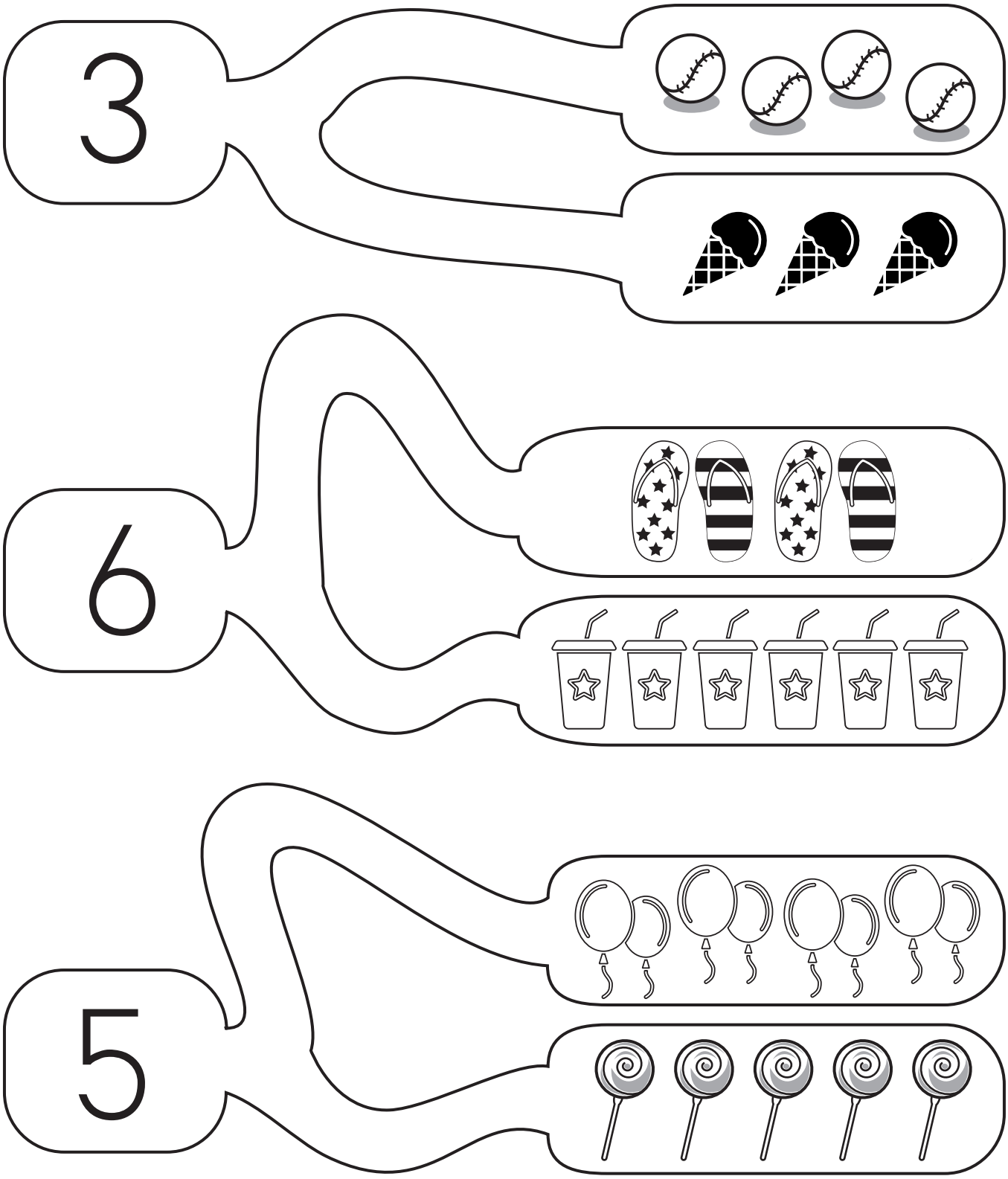

Draw a line from the number along the path to the matching number of items we'll have fun with this summer: