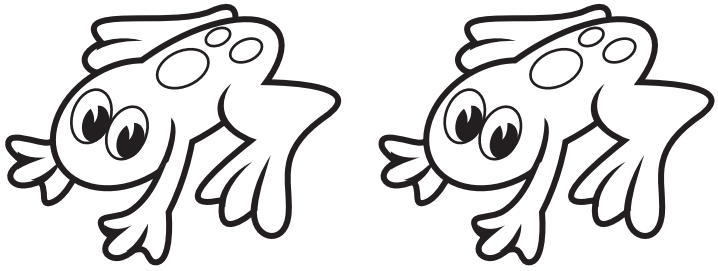

Directions: Color and count the pictures. Count the TouchPoints. Fill in the bubble for the answer.

- 3
- 2

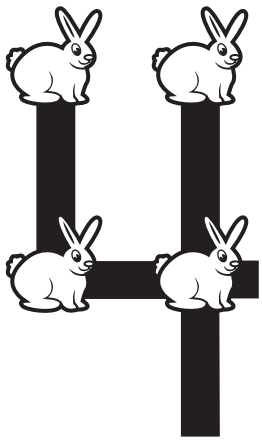

- 4
- 2

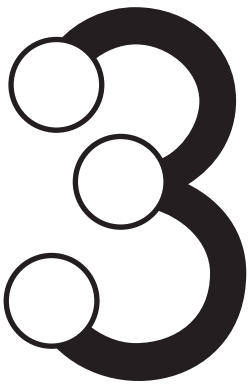

- 3
- 4

© 2024 TOUCHMATH® All rights reserved.

4 🪰. 4 🪰. How many 🪰 **in all**?

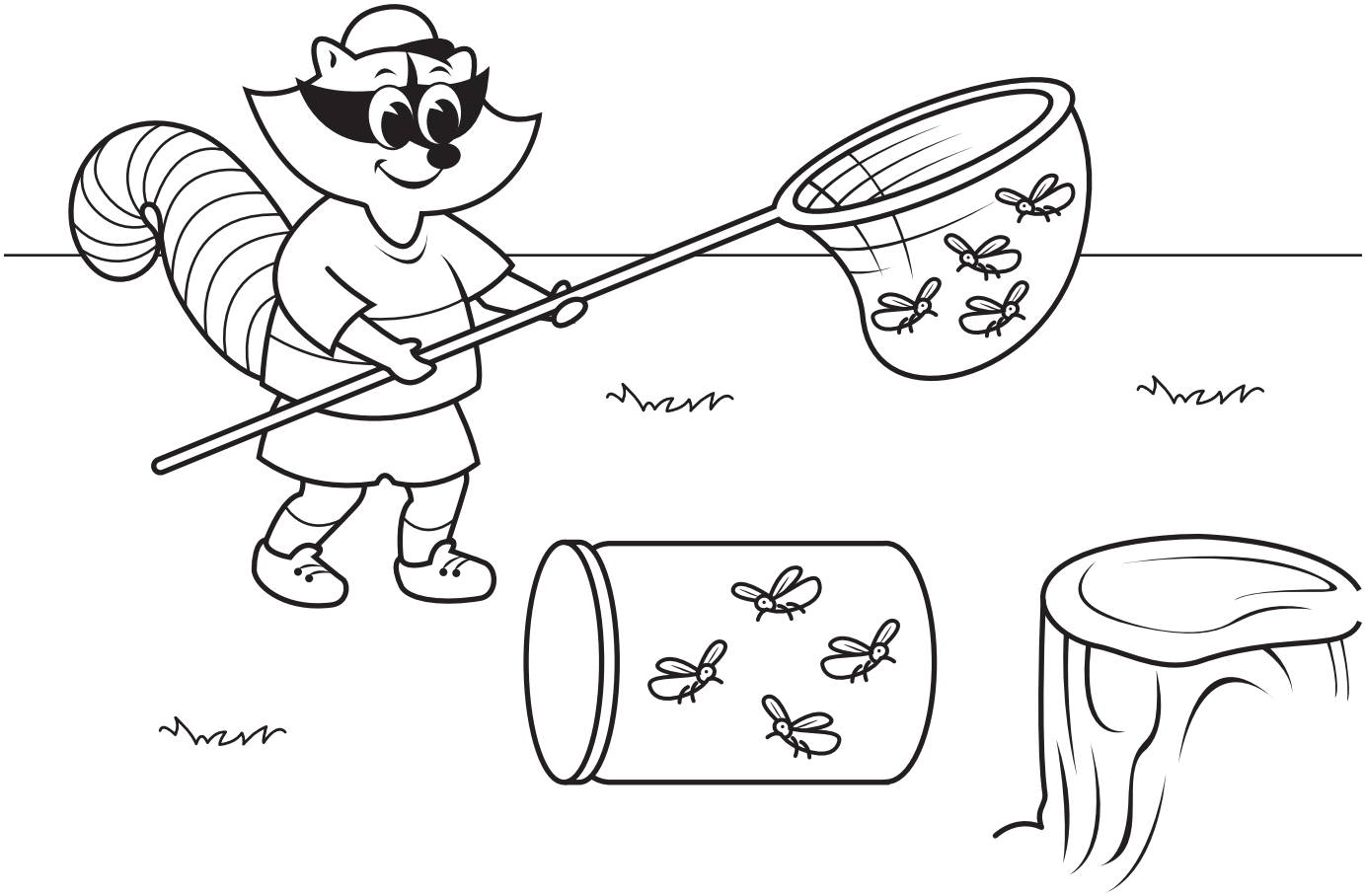

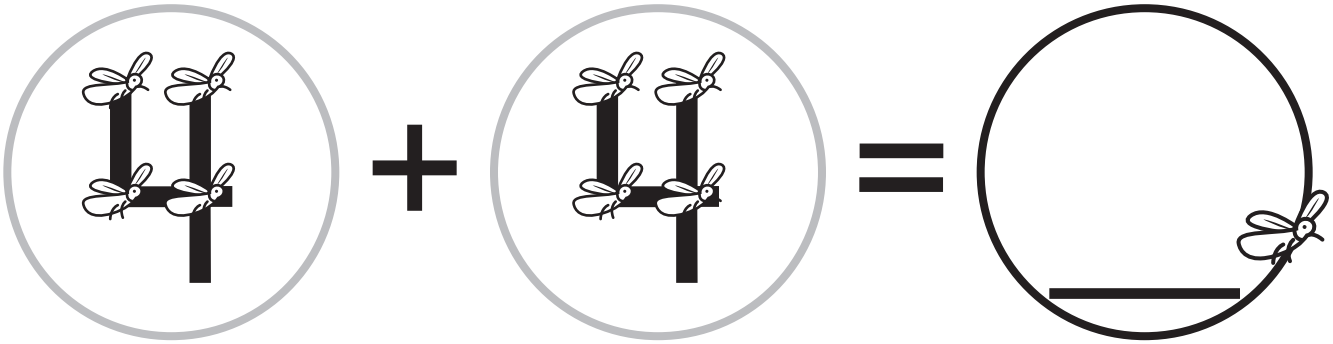