



Name _____

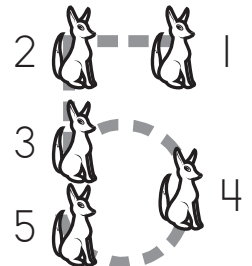





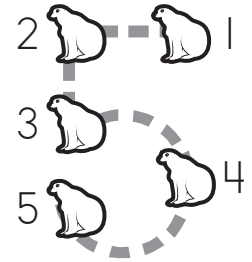


0

1

2


3

4





Name _____



$$3 \text{ (with bear icon)} - 2 \text{ (with bear icon)} = \underline{\hspace{1cm}} \text{ (with bear icon)}$$

$$3 \text{ (with bear icons)} - 2 \text{ (with bear icons)} = \underline{\hspace{1cm}} \text{ (with bear icon)}$$

$$3 \text{ (with circles)} - 2 \text{ (with circles)} = \underline{\hspace{1cm}}$$