Today the TouchMath CritterCrew is making Thanksgiving pies. Each Critter brings something to help make the pies. They all wait in line. Match the correct number to each Critter's place in line. Then read the number words in order beginning with MirabelMouse, 1st (first).

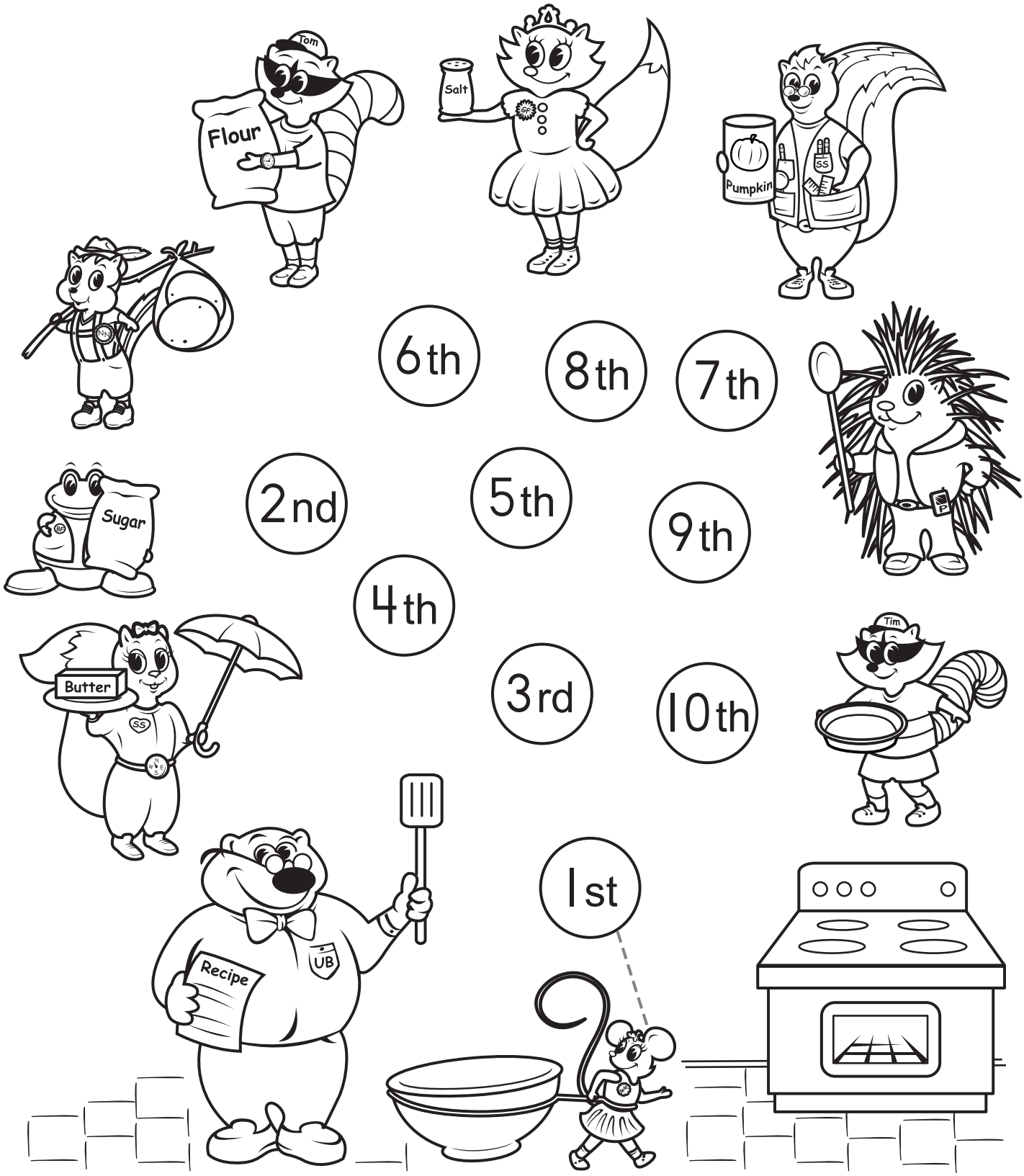

Foods are often measured in pounds or ounces.

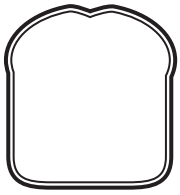

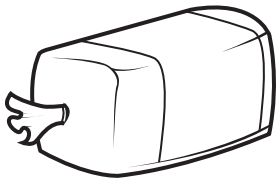

A slice of bread
1 oz.

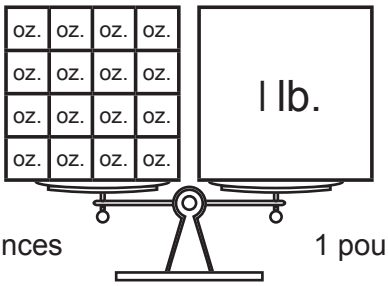

A loaf of bread
1 lb.

16 ounces 1 pound.

Ring the best estimate of weight for each food item below.

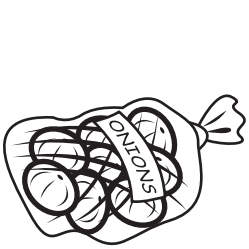

3 ounces 3 pounds

5 ounces 5 pounds

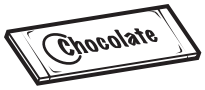

2 ounces 2 pounds

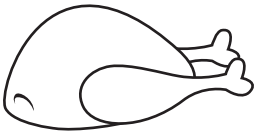

8 ounces 8 pounds

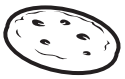

1 ounce 1 pound

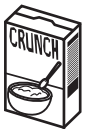

10 ounces 10 pounds

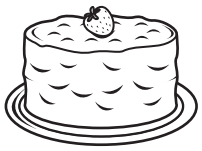

2 ounces 2 pounds

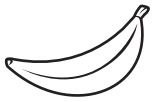

4 ounces 4 pounds

Draw a food item that weighs **less** than 1 pound.

Draw a food item that weighs **more** than 1 pound.