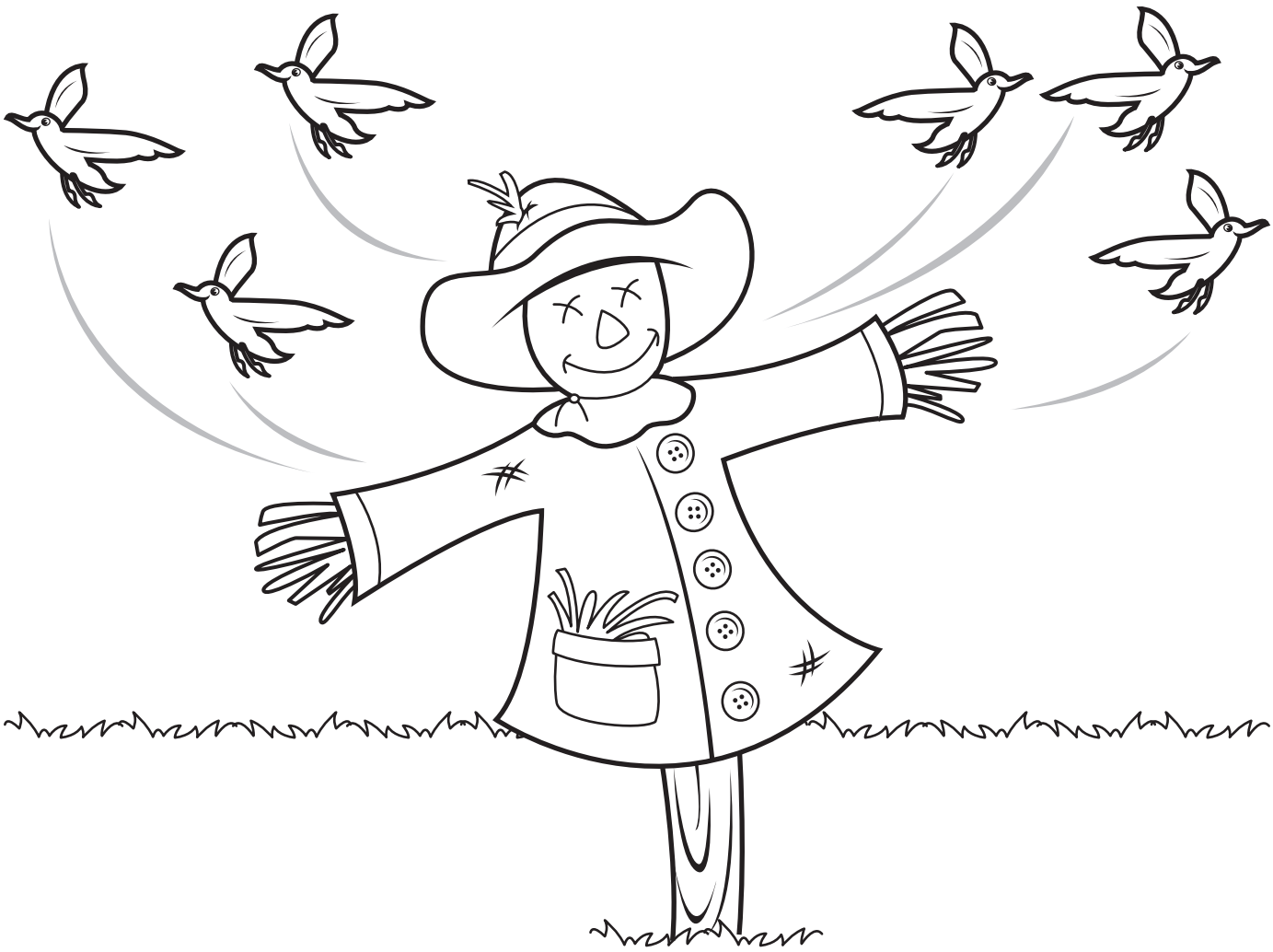

How many crows are left after they flew away from the scarecrow?

6 . 6 . How many are **left**?

6 − 6 = ___

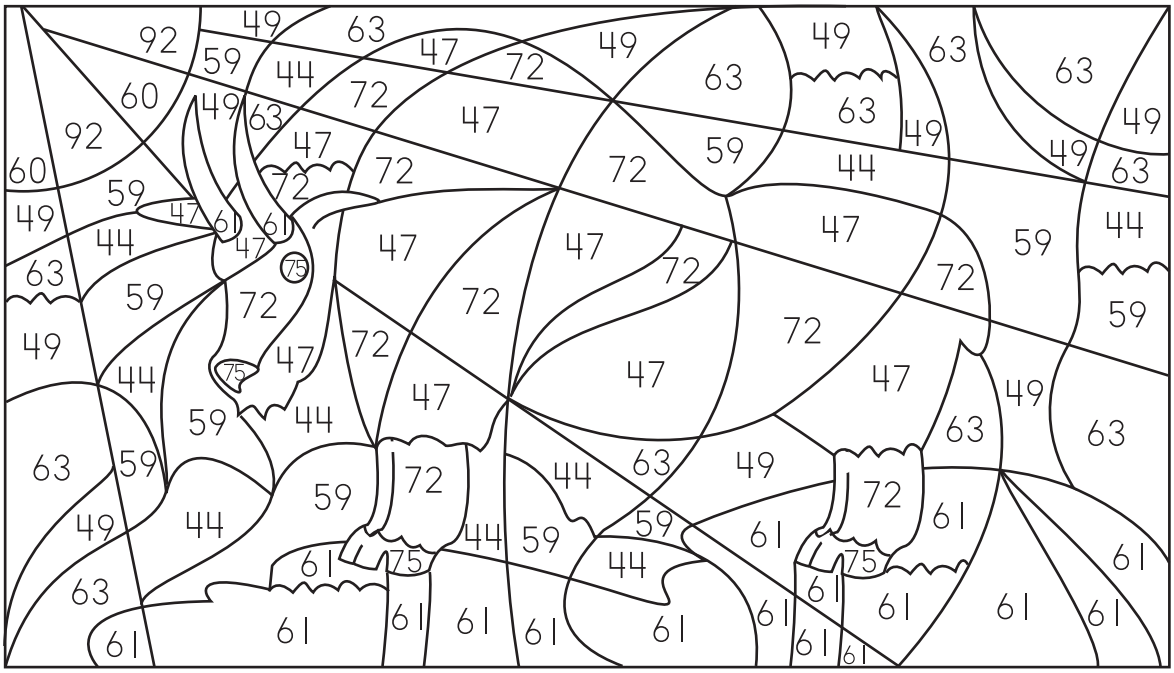

Solve the problems. Match the answers to the numbers in the picture and color using the correct marker.

36 + 25 = ____ brown	17 + 32 = ____ orange	42 + 50 = ____ yellow	26 + 18 = ____ red	31 + 41 = ____ tan
58 + 17 = ____ black	24 + 23 = ____ tan	19 + 44 = ____ orange	30 + 29 = ____ red	45 + 15 = ____ yellow