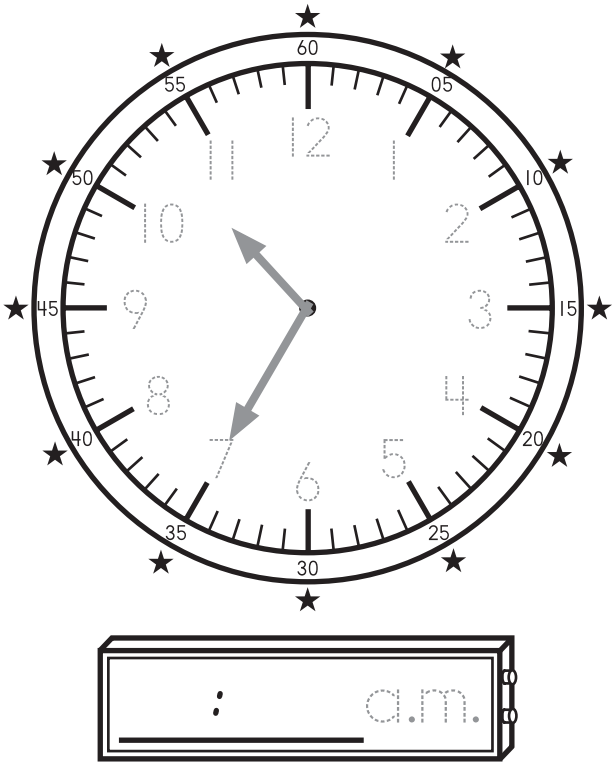

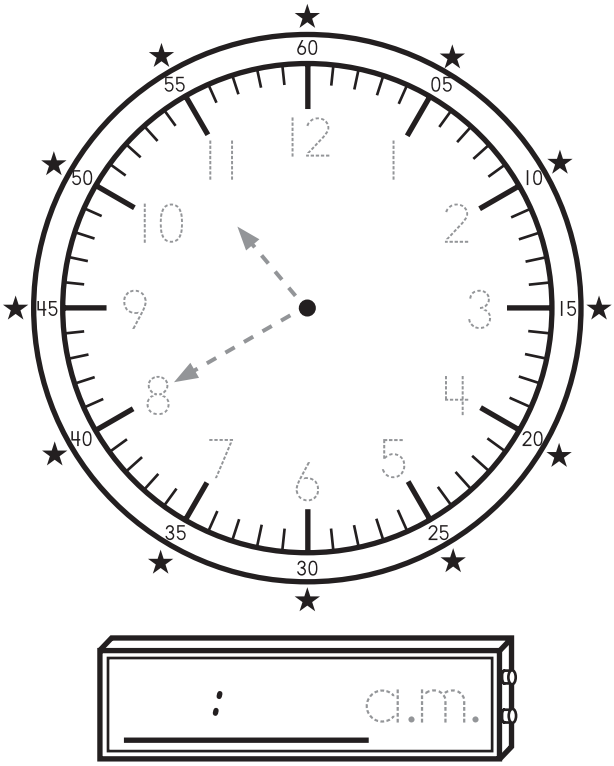

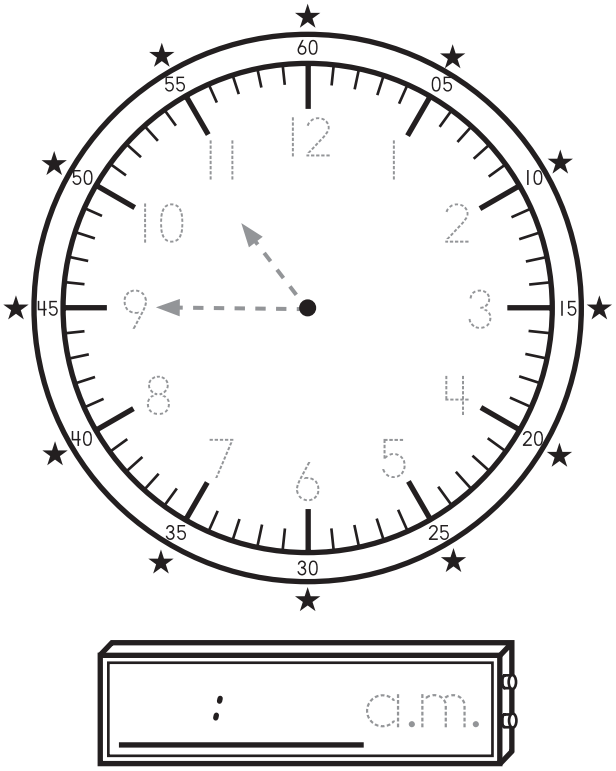

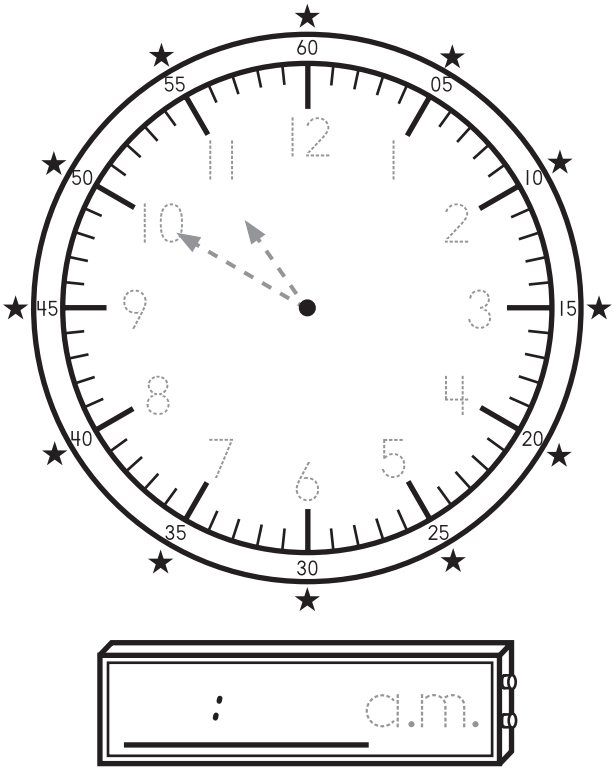

Trace the numbers and hands on the analog clock. Write the digital time. Trace a.m.

Match the coins or bill in the center column to the values in the first and third columns.

$0.05	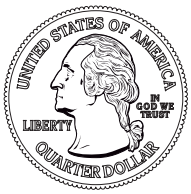	5¢
$1.00	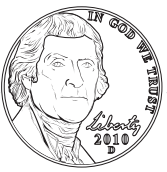	25¢
$0.25	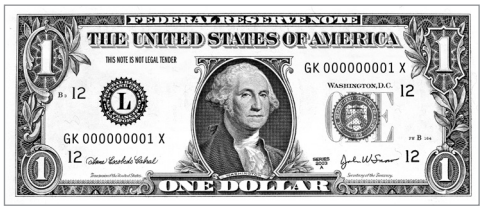	1¢
$0.01	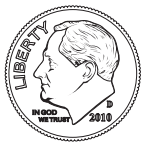	100¢
$0.10	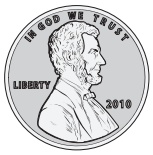	10¢